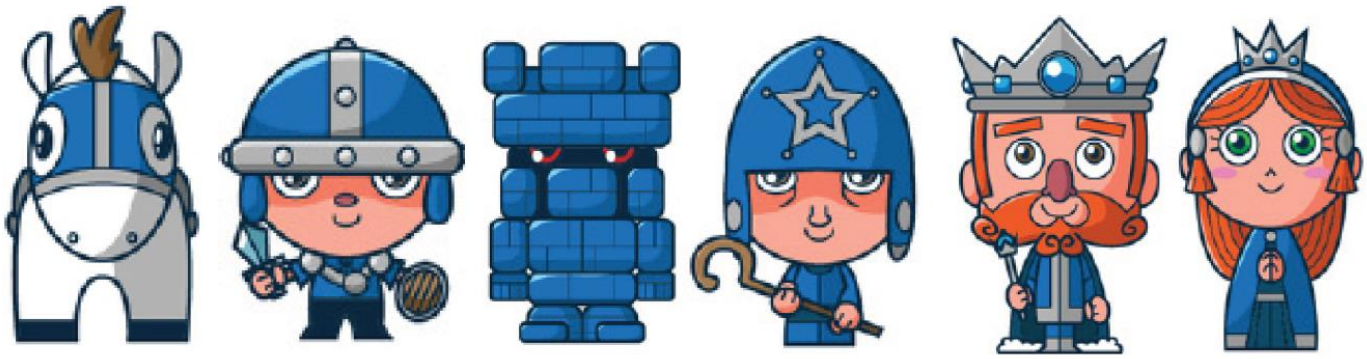

Draw a line between the chess piece
and its correct value

100	5	9	1	3

Are these pieces equal in value?
Put the correct symbol

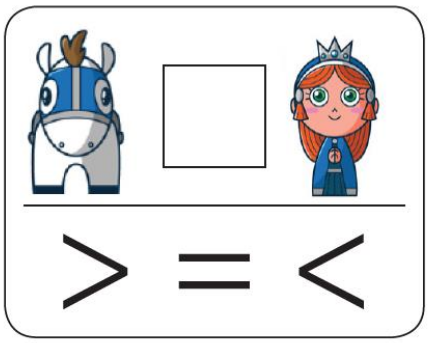

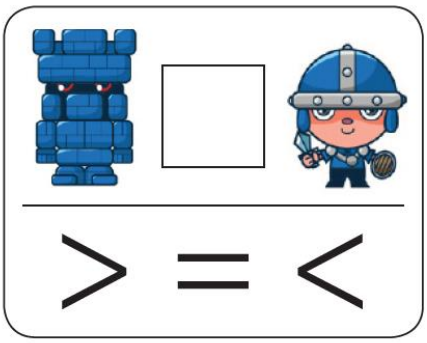

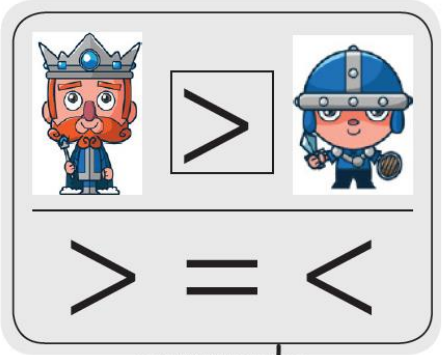

example

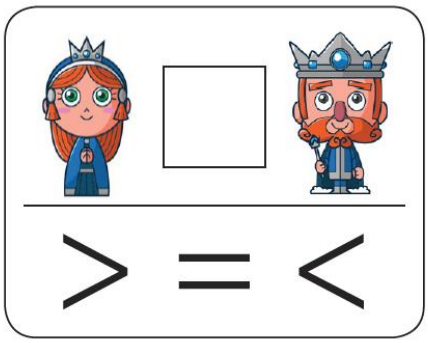

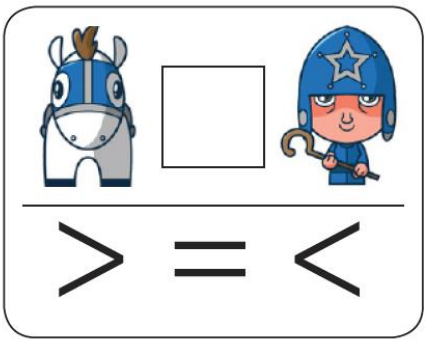

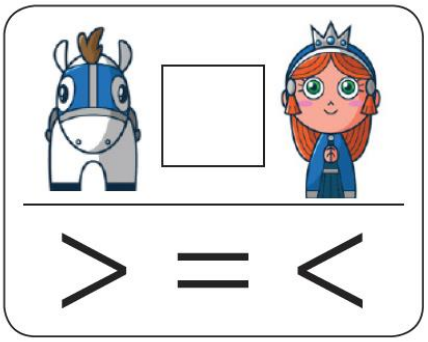